CALCULS D'AIRES ★ 6

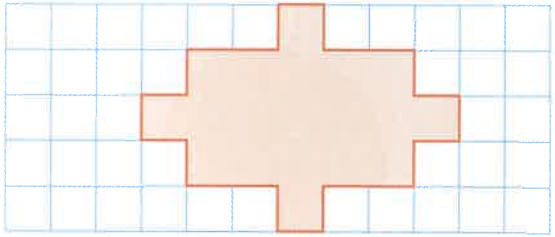

Calcule l'aire de la figure.

A ..... carreaux

CALCULS D'AIRES ★ 7

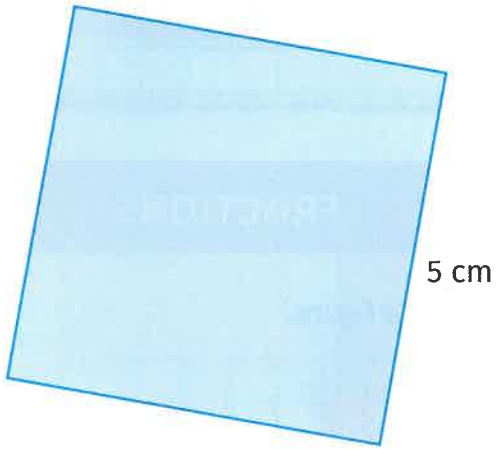

Calcule l'aire du carré.

A ..... cm^2

CALCULS D'AIRES ★ 8

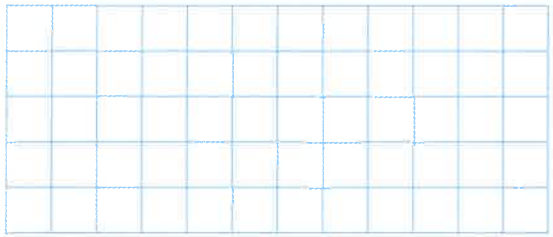

Construis un carré dont l'aire mesure 16 carreaux.

CALCULS D'AIRES ★ 9

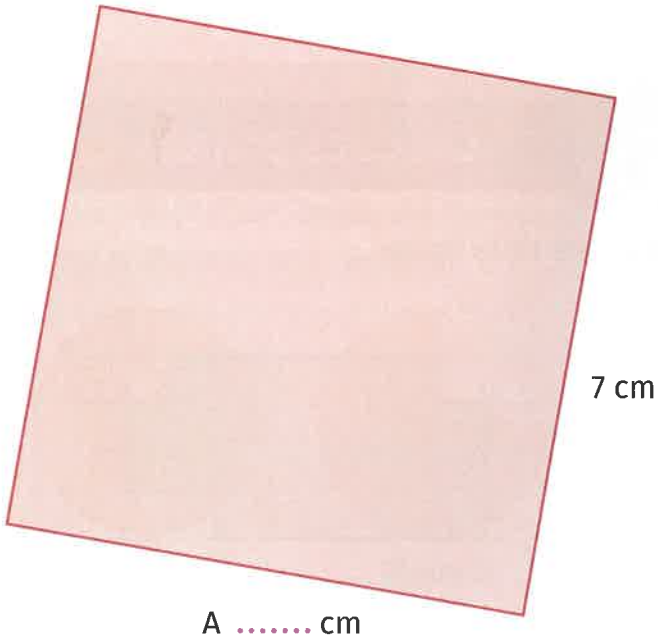

Calcule l'aire du carré.

A ..... cm